ΔΗΜΟΤΙΚΟ ΣΧΟΛΕΙΟ …….

Όνομα: _____ Τάξη: _____

Εξάσκηση στους πίνακες

1.

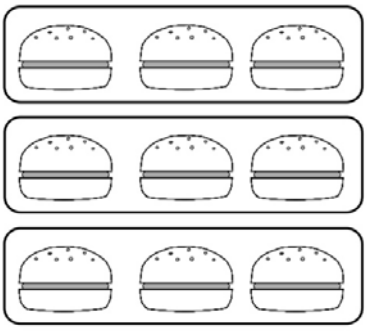

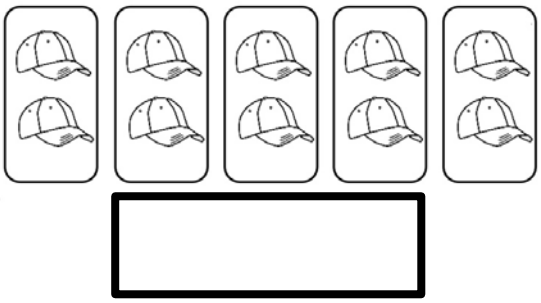

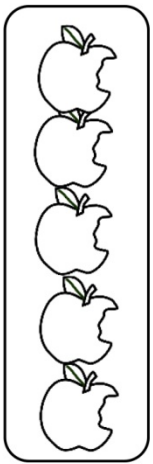

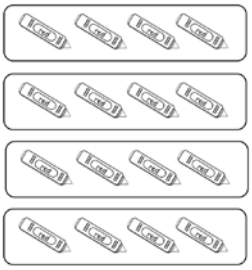

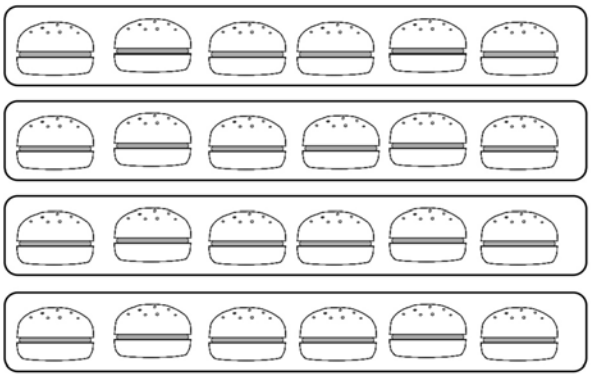

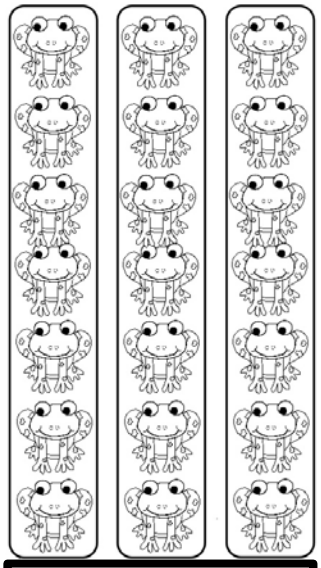

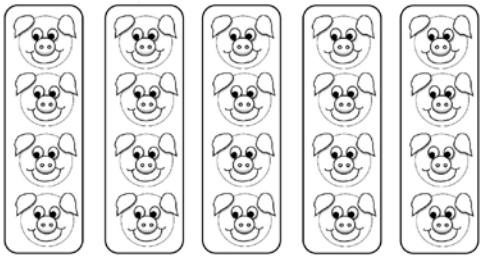

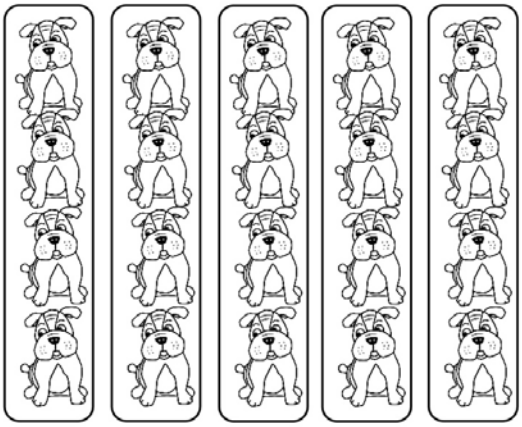

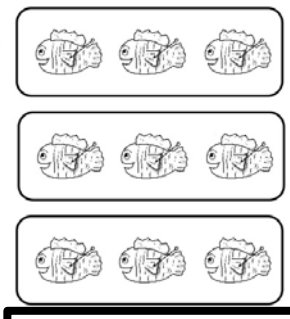

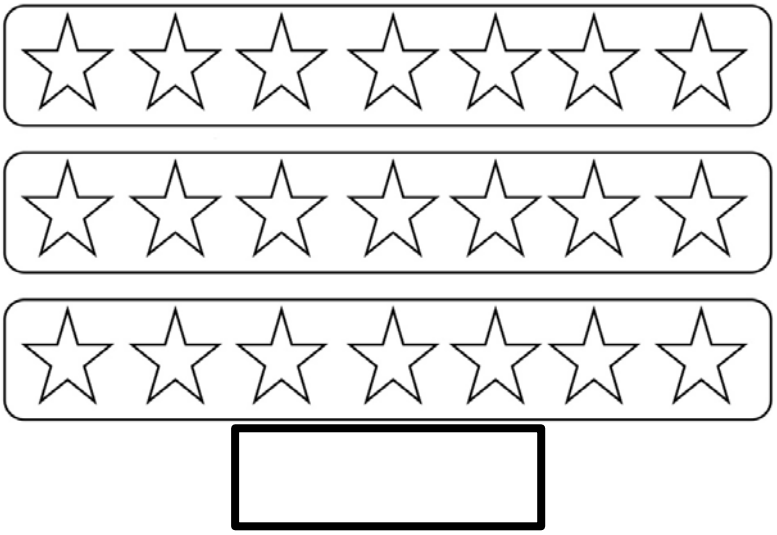

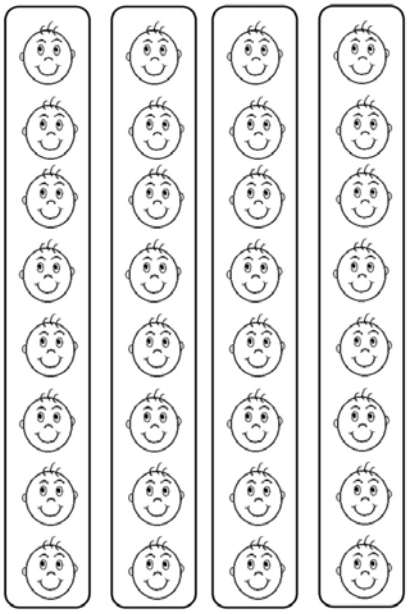

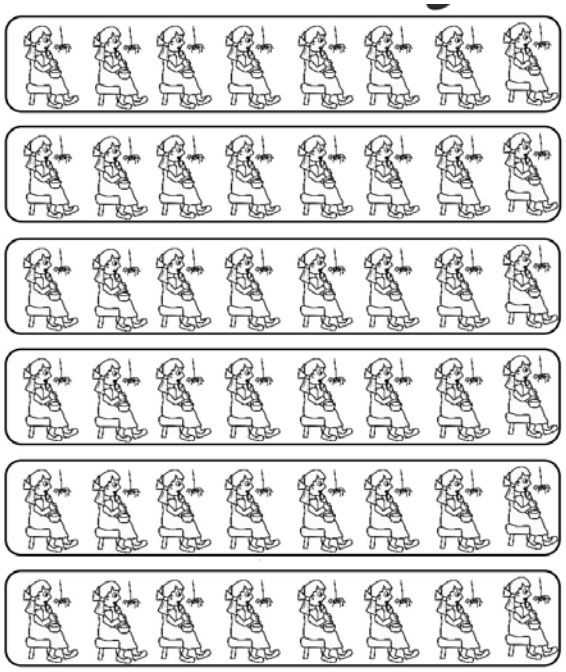

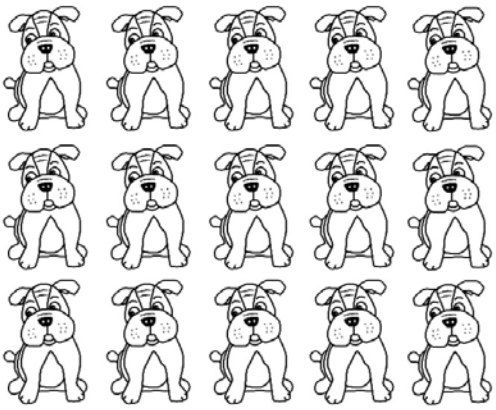

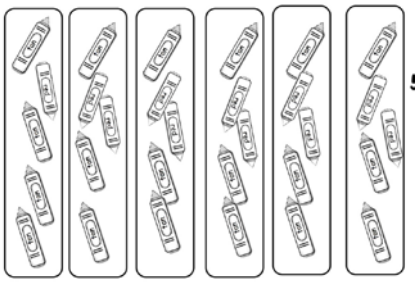

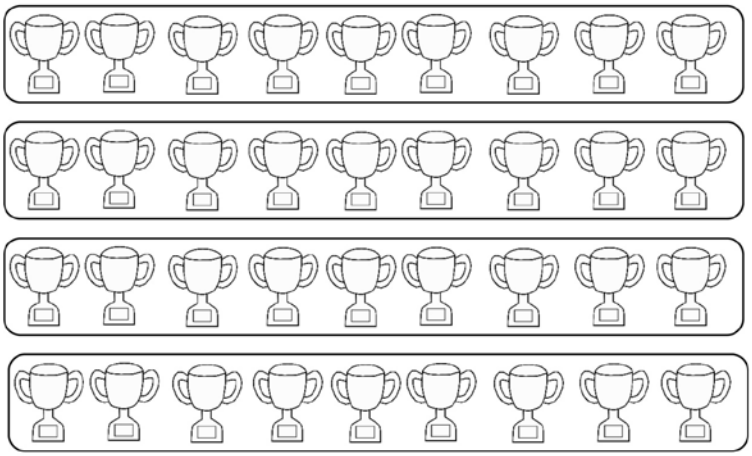

Γράφω την κατάλληλη μαθηματική πρόταση: